Learning Enhancement Team

University of East Anglia
STUDENT SUPPORT SERVICE

Worksheet: Sine and Cosine Rules

Model answers to this sheet

Sine Rule study guide

Cosine Rule study guide

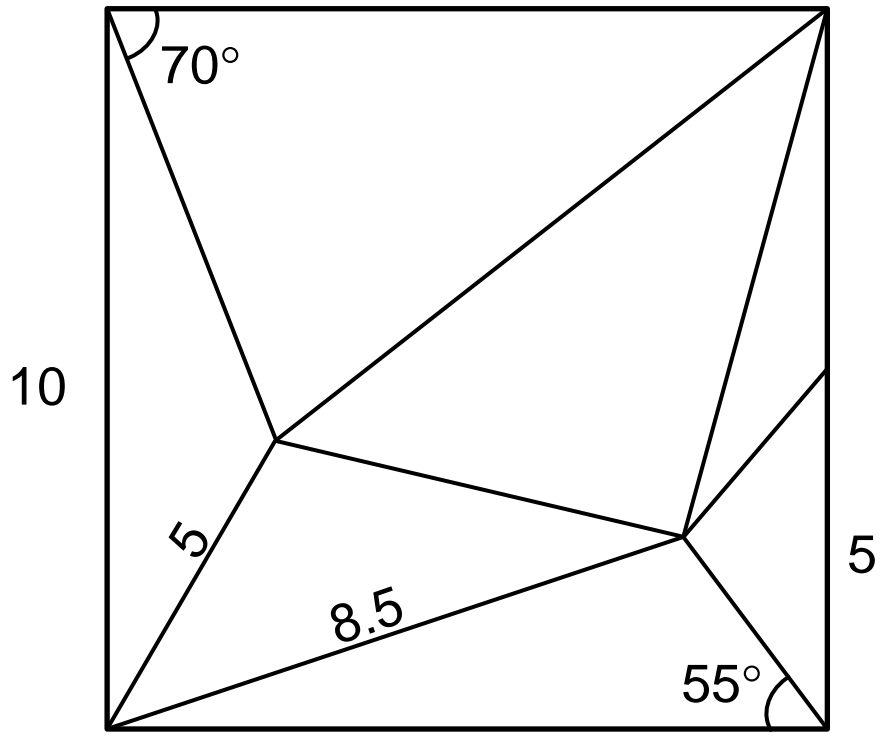

Calculate the length of all the sides and the size of all the angles in the triangles shown in the 10 by 10 **square** below. Give your answers to the length of the sides and the size of the angles to two decimal places.

This worksheet is one of a series on mathematics produced by the Learning Enhancement Team.

Scan the QR-code with a smartphone app for more resources.

CC BY NC SA

University of East Anglia
STUDENT SUPPORT SERVICE